Section II (continued)

Question 19 (7 marks)

(a) Why is it recommended that the earth lead be removed first and replaced last when disconnecting or connecting an automotive battery? **1**

for safty reasons, so you don't get a shock, so you don't damage the battry, & cause it the proper way to do it.

(b) What does CCA refer to in an automotive battery? **1**

Cold Cranking Amps.

Question 19 continues on page 14

Question 19 (continued)

(c)

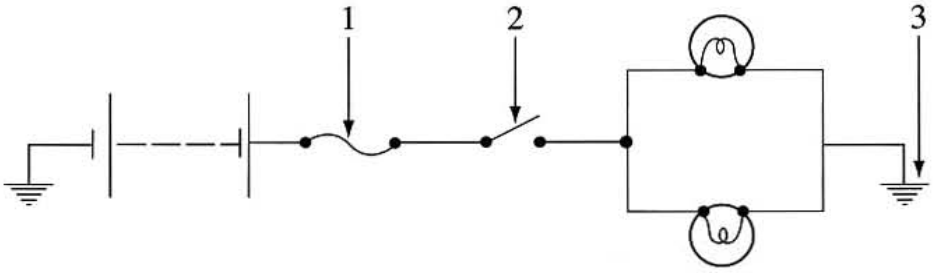

This diagram shows some components in an electrical circuit. **3**

Complete the table naming and describing the function of each numbered component.

Component	Name	Function
1	fuse	~~es~~ excessive current.
2	switch	Turn on & off
3	Earthed	connecting or ~~the~~ completing the circuit

(d)

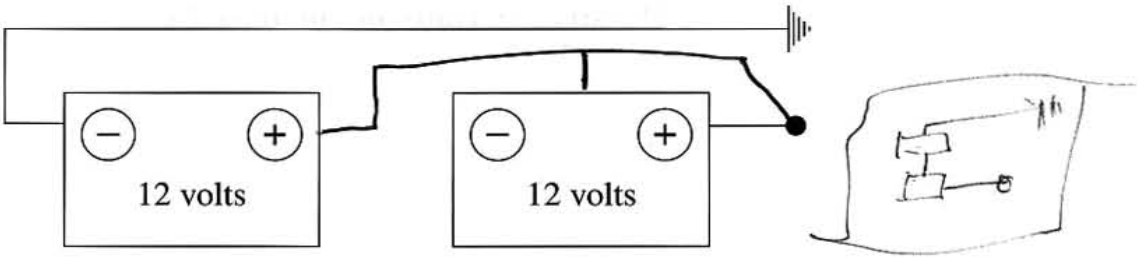

In the diagram below, draw lines to show how to connect the terminals to increase battery output voltage to 24 volts. **1**

(e)

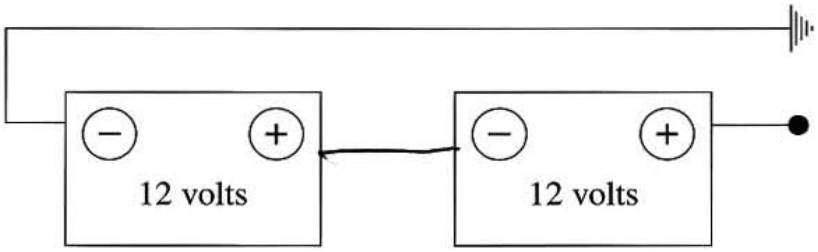

In the diagram below, draw lines to show how to connect the terminals to maintain battery output voltage at 12 volts. **1**

End of Question 19